AP Human Geography – Summer Assignment

AP Human Geography is a college-level course that requires analytical skills of the impact that geography plays in our ever-changing world. Beyond learning the locations of physical and political features, this course focuses on the interactions between humans and their environment. As a prerequisite to this course, it is imperative you enter the class with an understanding of basic geographic knowledge and skills. Through your summer assignment, you will be introduced to the basics of Human Geography and a much-needed understanding of where on Earth things are located.

Part I: Human Geography Article Reviews

Using reliable Human Geography resources, select 14 articles relating to each chapter of the selected textbook we will use in class. Read each article you select and complete an article summary. The chapter topics include:

- Ch. 1: Thinking Geographically
- Ch. 2: Population
- Ch. 3: Migration
- Ch. 4: Folk and Popular Culture
- Ch. 5: Language
- Ch. 6: Religion
- Ch. 7: Ethnicity
- Ch. 8: Political Geography
- Ch. 9: Development
- Ch. 10: Agriculture
- Ch. 11: Industrialization
- Ch. 12: Settlements + Services
- Ch. 13: Urban Patterns
- Ch. 14: Resource Issues

Each article summary should be an individual document, in numbered order. Type 12 font, double-spaced paragraph format and proper indentions and paragraph spacing.

Human Geography Article Summary

Topic: _____ Ch. _____ Date: _____

Author: _____ Publication: _____

Title: _____ Date Published: _____

Author's Main Points

Summary

Human Geography Article Summary

Significance to Human Geography

Map

Citation

Part II: Country Profile

Using a country of your choice, complete a country profile notebook following the directions below. You will need a 3-prong folder to complete your country profile. On the front cover display a creative image of your country with the following information:

- Country Name
- World Region
- Your Name

Page 1: Using the CIA World Factbook Country Profile page, complete the attached Demographic Profile

Page 2: Create a physical and political map for your country, labeling important physical + political features important to your designated country. Utilize a map legend to identify all physical + political features as well as major landmarks and other important features of your chosen country. You may use an additional copy of the attached maps for Part 3 of the Summer Assignment.

Page 3: Pictures of what makes your country unique – people, food, buildings, monuments, culture, cities, resources with captions describing each image and its significance to your country. There may be more than one image per page, so you choose.

Page 4: Complete 3 current event articles for your country. These articles should demonstrate the importance of geography and human-environment interaction. Relevant topics can include but not be restricted to: population, migration, culture, language, religion, social change, political geography, development, agriculture, industrialism, settlements + services, urban patterns, resources. An attached current event article analysis sheet can be found below. Each current event must be typed, 12 font, double-spaced and 1 page in length.

Demographic Profile of _____

Total Population

Population Pyramid

Sex Ratio –

CBR –

CDR –

NIR –

Life Expectancy (at birth) –

GDP –

GDP per capita –

GDP per sector

Agriculture –

Industry –

Services –

Social Indicators

HDI –

DTM Stage –

Physician Density –

Hospital Beds Ratio –

Years Schooling –

GII –

Food Security Index –

Unemployment Rate

Largest Export Partner

Electricity Consumption

Petroleum Consumption

Natural Gas Consumption

# of Telephones

# of Cellphones

# of Internet users

Resources

Dominant Ethnicity

Dominant Language

Dominant Religion

Exports in Dollars

Imports in Dollars

Export Resource

Export Commodities

Import Commodities

Import Resource

CURRENT EVENT FORM

Title of Article: _____

Author: _____ Date of Article: _____

Source: _____

Circle the appropriate theme that applies to the content of the article.

Population Migration Development Political Geography

Food & Agriculture Culture (Religion, Language, Ethnicity)

Industry & Manufacturing Urban Geography (Cities)

This article was about: _____

_____

_____

_____

_____

_____

Location: _____

Describe how this event can impact the world: _____

_____

_____

_____

_____

_____

_____

_____

Connection to geography theme: _____

_____

_____

_____

_____

Predict future outcomes from this event: _____

_____

_____

_____

_____

_____

_____

_____

_____

Part III: Map Packet

Directions: Find and label the political entities and physical features listed below. Please, use only the maps provided for this assignment. Be sure to mark items on the appropriate map, as indicated. Use the colors and symbols on the sheet at the end of the political + physical features packet. Do NOT place letters and numbers on your map. If you cannot fit a name on your map, draw lines and write the name out to the side. All labels should be neat and horizontal. Pace yourself so that you have plenty of time to complete this assignment throughout the summer.

A. North America

a. Label each of the territories of Canada:

i. New Brunswick
ii. Prince Edward Island
iii. Nova Scotia
iv. Newfoundland and Labrador
v. Quebec
vi. Ontario
vii. Manitoba
viii. Saskatchewan
ix. Alberta
x. British Columbia
xi. Yukon Territory
xii. Northwest Territory
xiii. Nunavut

b. Label the United States (50 states)

c. Label the following major cities:

i. Washington D.C.
ii. Ottawa
iii. New York City
iv. Chicago
v. Toronto

d. Label and color the following physical features:

i. Rocky Mountains
ii. Lake Superior
iii. Lake Michigan
iv. Lake Huron
v. Lake Erie
vi. Lake Ontario
vii. Pacific Ocean
viii. Atlantic Ocean
ix. Great Basin
x. Great Plains
xi. Appalachian Mountains
xii. Gulf of Mexico
xiii. Mississippi River
xiv. Great Salt Lake

B. Central America

a. Label each of the following countries:

i. Mexico
ii. Guatemala
iii. Belize
iv. El Salvador
v. Honduras
vi. Nicaragua
vii. Costa Rica
viii. Panama
ix. Cuba
x. Jamaica
xi. Bahamas
xii. Haiti
xiii. Dominican Republic
xiv. Puerto Rico

b. Label the following major cities:

i. Mexico City
ii. Havana

c. Label and color the following physical features:

i. Gulf of Mexico
ii. Pacific Ocean
iii. Atlantic Ocean
iv. Panama Canal
v. Baja California
vi. Yucatan Peninsula
vii. Isthmus of Panama

C. South America

a. Label each of the following countries:

i. Colombia
ii. Peru
iii. Venezuela
iv. Guyana
v. Suriname
vi. French Guiana
vii. Ecuador
viii. Brazil
iv. Bolivia
x. Paraguay
xi. Chile
xii. Argentina
xiii. Uruguay

b. Label the following major cities:

i. Sao Paulo
ii. Bogota
iii. Lima
iv. Rio de Janeiro

c. Label and color the following physical features:

i. Pacific Ocean
ii. Atlantic Ocean
iii. Andes Mountains
iv. Cape Horn
v. Amazon River

D. Africa

a. Label each of the following countries:

i. Morocco
ii. Algeria
iii. Egypt
iv. Tunisia
v. Libya
vi. Western Sahara
vii. Mauritania
viii. Mali
ix. Niger
x. Chad
xi. Sudan
xii. South Sudan
xiii. Ethiopia
xiv. Eritrea
xv. Djibouti
xvi. Somalia
xvii. Senegal
xviii. Gambia
xix. Guinea-Bissau
xx. Guinea
xxi. Sierra Leone
xxii. Liberia
xxiii. Cote D'Ivoire
xxiv. Burkina Faso
xxv. Ghana
xxvi. Togo
xxvii. Benin
xxviii. Nigeria
xxix. Cameroon
xxx. Central African Republic
xxxi. Equatorial Guinea
xxxii. Sao Tome & Principe
xxxiii. Gabon
xxxiv. Congo
xxxv. Democratic Republic of the Congo
xxxvi. Uganda
xxxvii. Kenya
xxxviii. Rwanda
xxxix. Burundi
xl. Tanzania
xli. Angola
xlii. Zambia
xliii. Malawi
xliv. Mozambique
xlv. Madagascar
xlvi. Namibia
xlvii. Botswana
xlviii. Zimbabwe
xlix. Swaziland
l. Lesotho
li. South Africa

b. Label the following major cities:

i. Cairo
ii. Lagos
iii. Johannesburg
iv. Kinshasa
v. Khartoum
vi. Mogadishu
vii. Casablanca
viii. Nairobi
ix. Dar es Salaam
x. Tangiers

c. Label and color the following physical features:

i. Nile River
ii. Congo River
iii. Lake Victoria
iv. Lake Chad
v. Indian Ocean
vi. Atlantic Ocean
vii. Mediterranean Sea
viii. Red Sea
ix. Sahara Desert
x. Strait of Gibraltar
xi. Cape of Good Hope
xii. Suez Canal

E. Middle East

a. Label each of the following countries:

i. Afghanistan
ii. Egypt
iii. Turkey
iv. Cyprus
v. Lebanon
vi. Israel
vii. Jordan
viii. Iraq
ix. Saudi Arabia
x. Iran
xi. Kuwait
xii. Bahrain
xiii. Qatar
xiv. United Arab Emirates
xv. Oman
xvi. Yemen
xvii. Syria

b. Label the following major cities:

i. Mecca (Makkah)
ii. Medina
iii. Cairo
iv. Jerusalem
v. Kabul
vi. Istanbul
vii. Riyadh
viii. Tehran
ix. Baghdad
x. Beirut

c. Label and color the following physical features:

i. Arabian Peninsula
ii. Sinai Peninsula
iii. Mediterranean Sea
iv. Caspian Sea
v. Red Sea
vi. Arabian Sea
vii. Dead Sea
viii. Persian Gulf
ix. Strait of Hormuz
x. Nile River
xi. Tigris River
xii. Euphrates River

F. South Asia

a. Label each of the following countries:

i. Afghanistan
ii. Pakistan
iii. Maldives
iv. Nepal
v. India
vi. Sri Lanka
vii. Bhutan
viii. Bangladesh

b. Label the following major cities:

i. Calcutta
ii. Mumbai
iii. New Delhi
iv. Karachi

c. Label and color the following physical features:

i. Arabian Sea
ii. Bay of Bengal
iii. Ganges River
iv. Indus River
v. Himalaya Mountains
vi. Mt. Everest
vii. K2

G. Southeast Asia

a. Label each of the following countries:

i. Vietnam
ii. Laos
iii. Cambodia
iv. Myanmar
v. Thailand
vi. Malaysia
vii. Indonesia
viii. Philippines
ix. Brunei
x. Singapore
xi. East Timor

b. Label the following major cities:

i. Jakarta
ii. Manila
iii. Kuala Lumpur
iv. Hanoi
v. Bangkok
vi. Yangon
vii. Phnom Penh

c. Label and color the following physical features:

i. Mekong River
ii. Indian Ocean
iii. Pacific Ocean
iv. Bay of Bengal
v. Gulf of Tonkin

H. East Asia

a. Label each of the following countries:

i. China
ii. Japan
iii. Mongolia
iv. North Korea
v. South Korea
vi. Taiwan

b. Label the following major cities:

i. Tokyo
ii. Beijing
iii. Shanghai
iv. Pyongyang
v. Hong Kong
vi. Taipei
vii. Seoul

c. Label and color the following physical features:

i. Himalaya Mountains
ii. Mount Fuji
iii. Gobi Desert
iv. Yellow River
v. Yangtze River
vi. Xi River
vii. Yellow Sea
viii. Pacific Ocean
ix. South China Sea
x. Sea of Japan

I. Russia and the Former Soviet Republics

a. Label each of the following countries:

i. Russia
ii. Belarus
iii. Ukraine
iv. Moldova
v. Georgia
vi. Armenia
vii. Turkmenistan
viii. Azerbaijan
ix. Tajikistan
x. Kyrgyzstan
xi. Kazakhstan
xii. Uzbekistan
xiii. Estonia
xiv. Latvia
xv. Lithuania

b. Label the following major cities:

i. Moscow
ii. St. Petersburg
iii. Kiev

c. Label and color the following physical features:

i. Arctic Ocean
ii. Lake Baikal
iii. Caspian Sea
iv. Aral Sea
vi. Barents Sea
vii. Baltic Sea
viii. Bering Sea
ix. Ural Mountains

v. Black Sea

J. Europe

a. Label each of the following countries:

i. Albania
ii. Andorra
iii. Austria
iv. Belarus
v. Belgium
vi. Bosnia and Herzegovina
vii. Bulgaria
viii. Croatia
ix. Czech Republic
x. Denmark
xi. Estonia
xii. Finland
xiii. France
xiv. Germany
xv. Greece
xvi. Hungary
xvii. Iceland
xviii. Ireland
xix. Italy
xx. Latvia
xxi. Liechtenstein
xxii. Lithuania
xxiii. Luxembourg
xxiv. Macedonia
xxv. Malta
xxvi. Moldova
xxvii. Monaco
xxviii. Montenegro
xxix. Netherlands
xxx. Norway
xxxi. Poland
xxxii. Portugal
xxxiii. Romania
xxxiv. Russia
xxxv. San Marino
xxxvi. Serbia
xxxvii. Slovakia
xxxviii. Slovenia
xxxix. Spain
xl. Sweden
xli. Switzerland
xlii. Turkey
xliii. Ukraine
xliv. United Kingdom
xlv. Vatican City (Holy See)

b. Label the following major cities:

i. London
ii. Paris
iii. Madrid
iv. Berlin
v. Athens
vi. Bucharest
vii. Vienna
viii. Lisbon
ix. Amsterdam
x. Stockholm

c. Label and color the following physical features:

i. Atlantic Ocean
ii. Baltic Sea
iii. North Sea
iv. Mediterranean Sea
v. Adriatic Sea
vi. Aegean Sea
vii. English Channel
viii. Strait of Gibraltar
ix. Black Sea
x. Thames River
xi. Rhine River
xii. European Alps
xiii. Pyrenees Mountains
xiv. Iberian Peninsula
xv. Scandinavian Peninsula

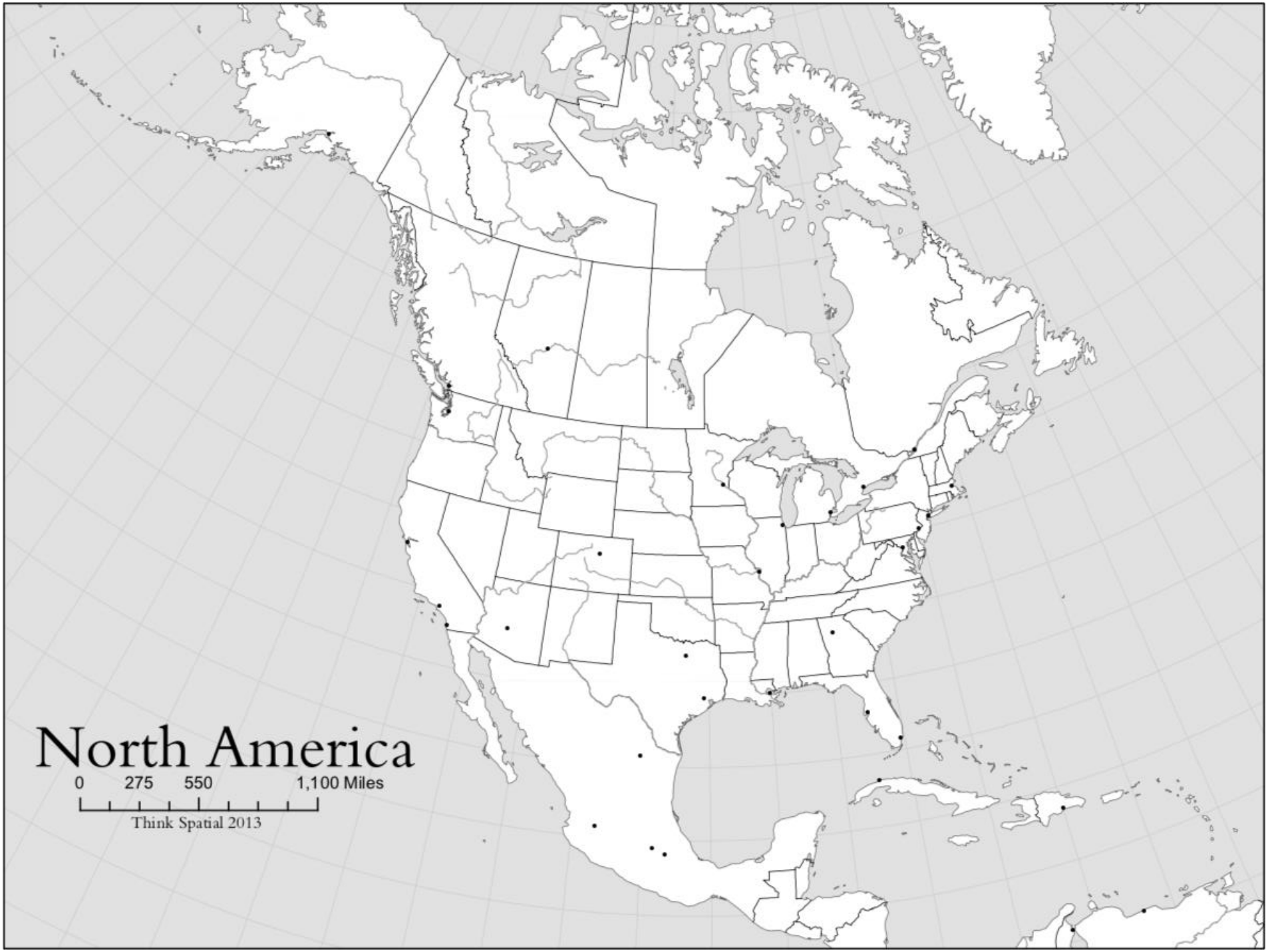
North America
0 275 550 1,100 Miles
Think Spatial 2013

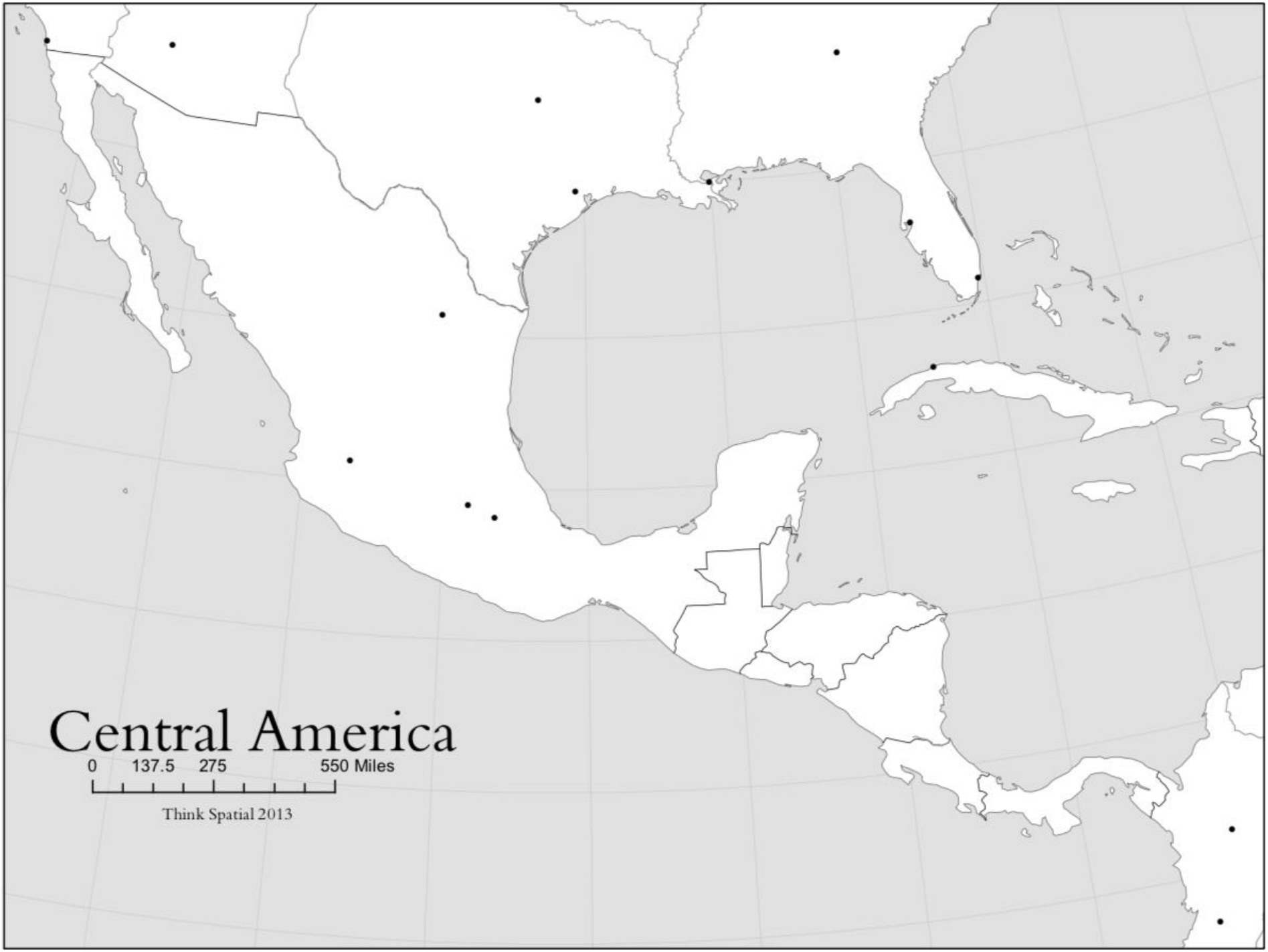
Central America
0 137.5 275 550 Miles
Think Spatial 2013

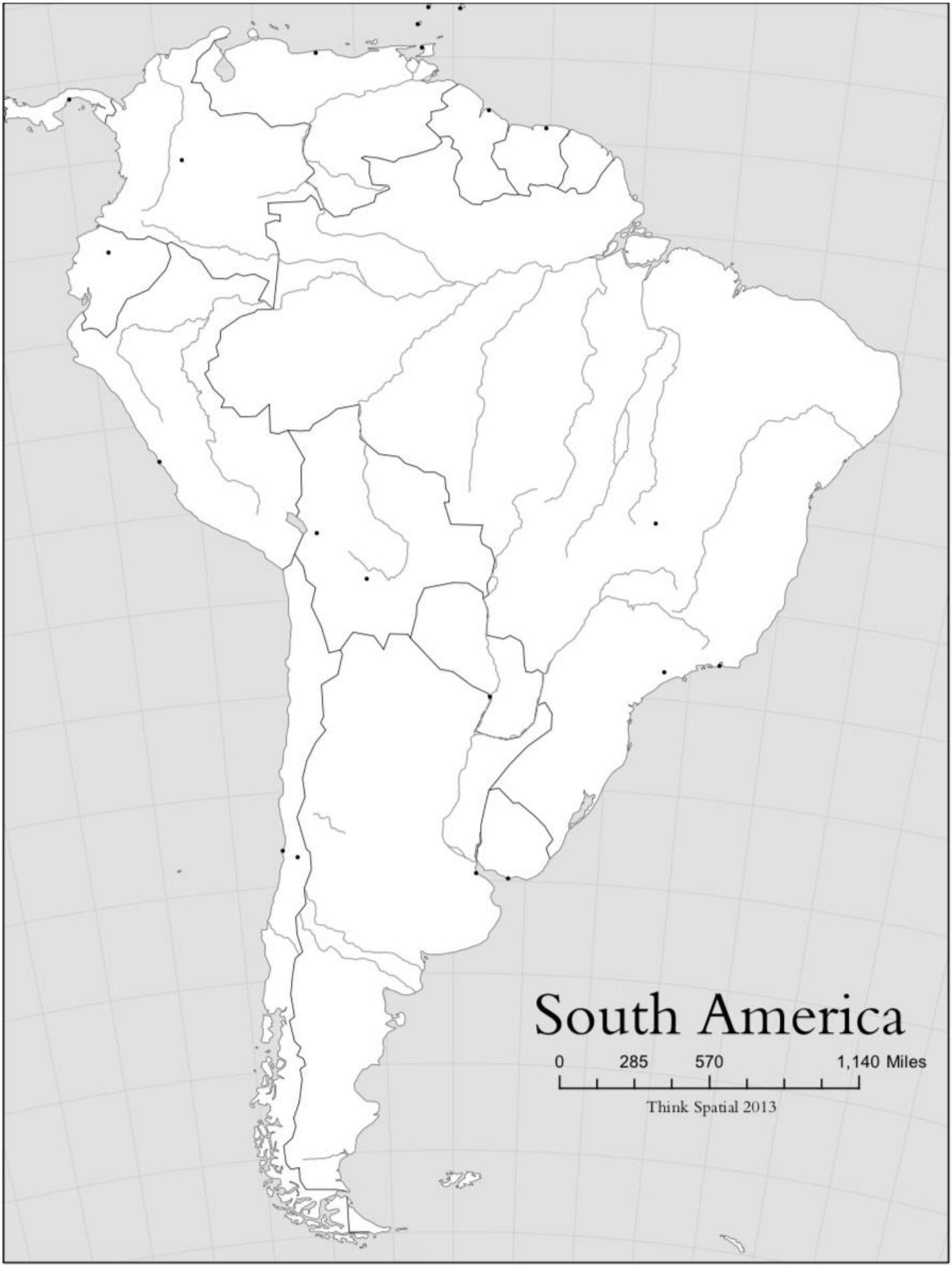
South America
0
285
570
1,140 Miles
Think Spatial 2013

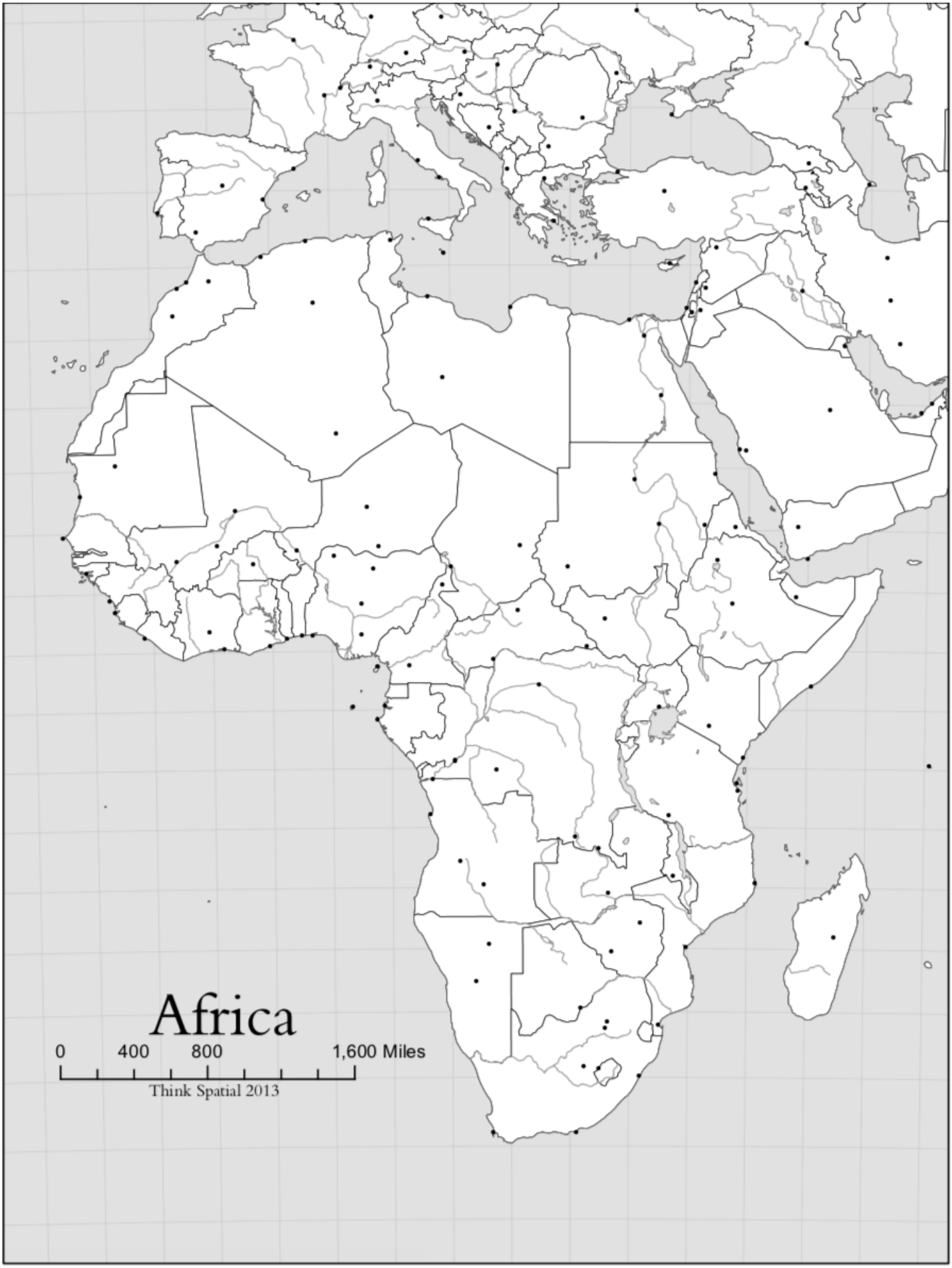
Africa
0
400
800
1,600 Miles
Think Spatial 2013

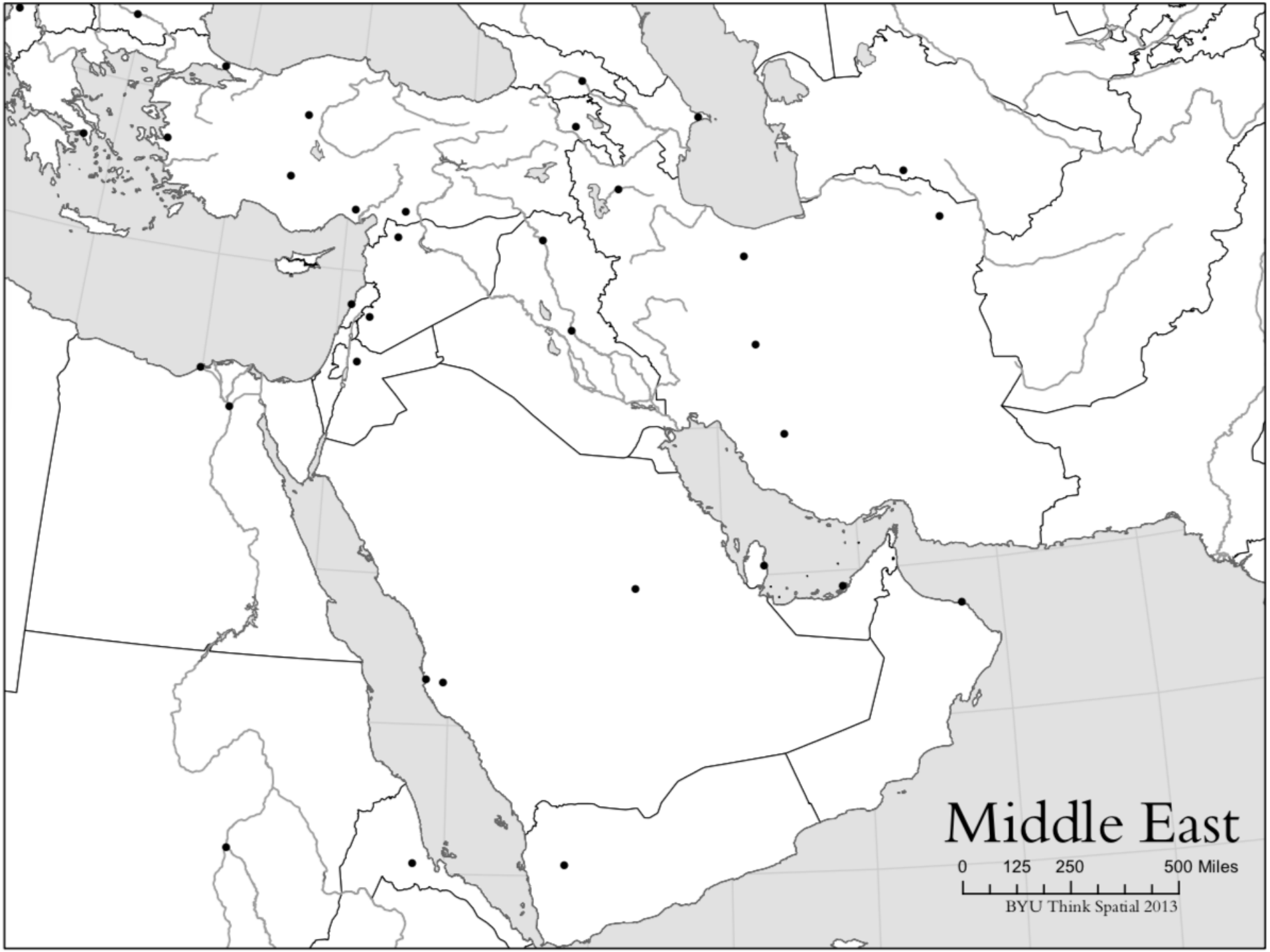
Middle East
0 125 250 500 Miles
BYU Think Spatial 2013

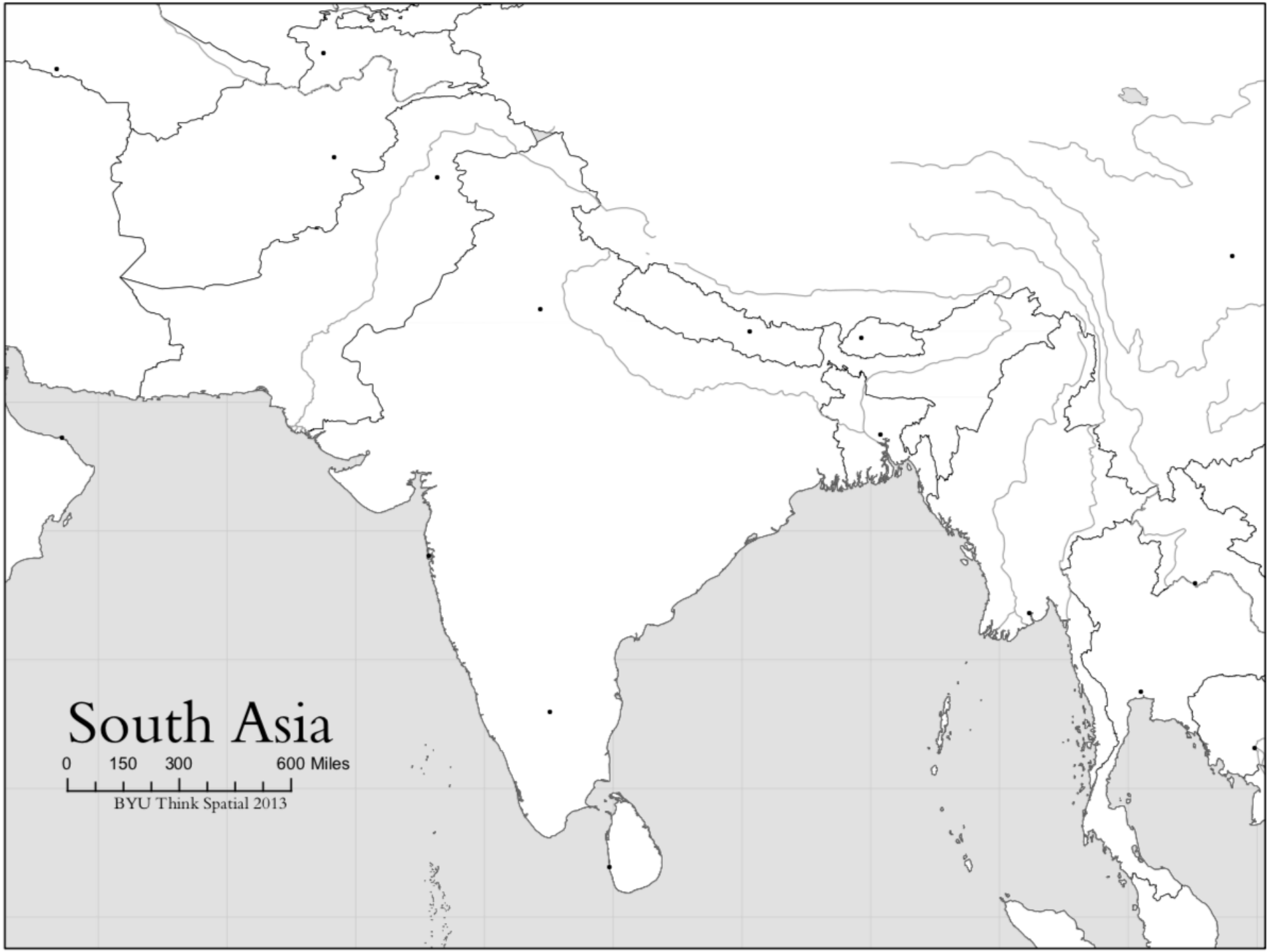
South Asia
0 150 300 600 Miles
BYU Think Spatial 2013

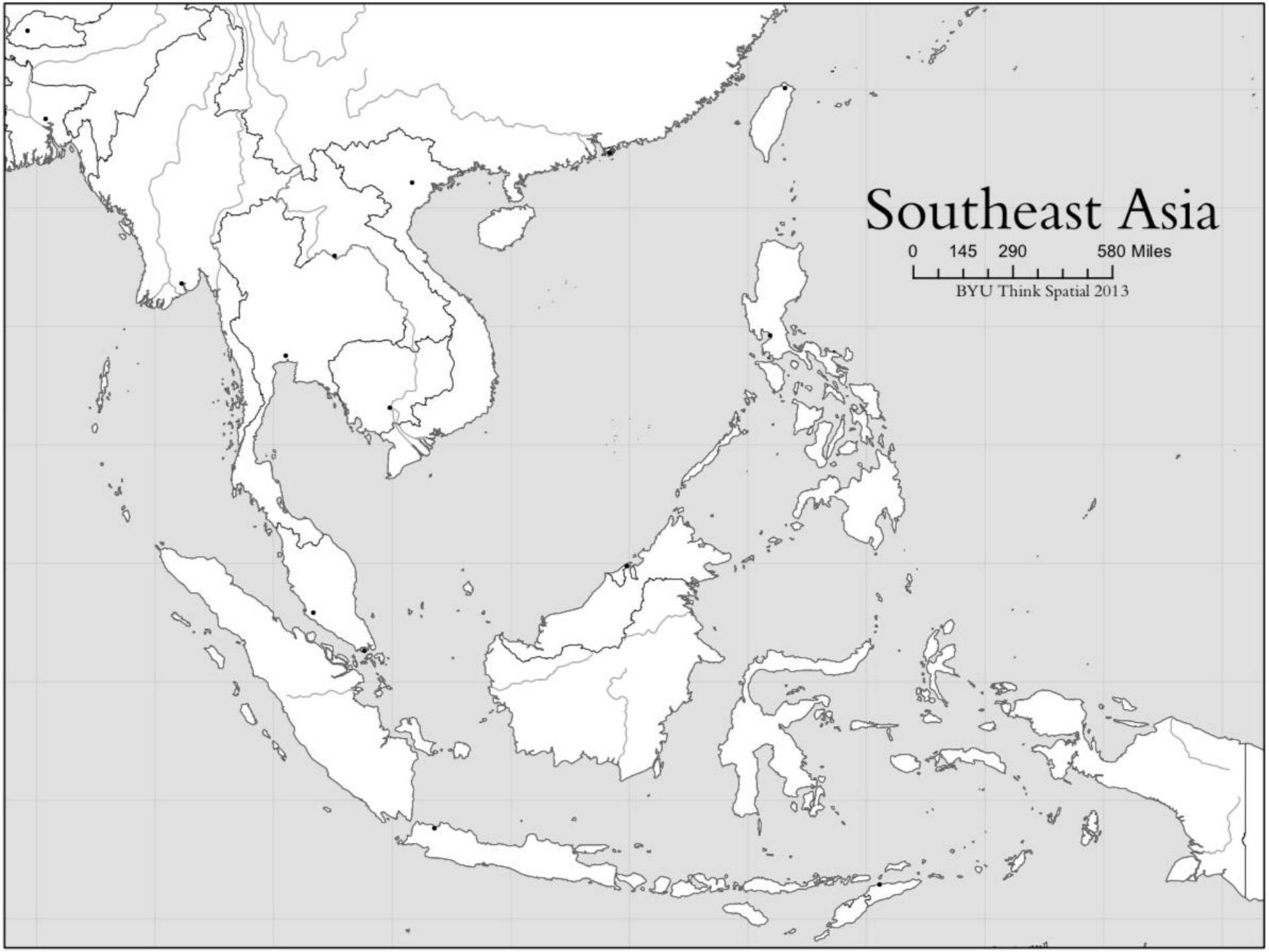
Southeast Asia
0 145 290 580 Miles
BYU Think Spatial 2013

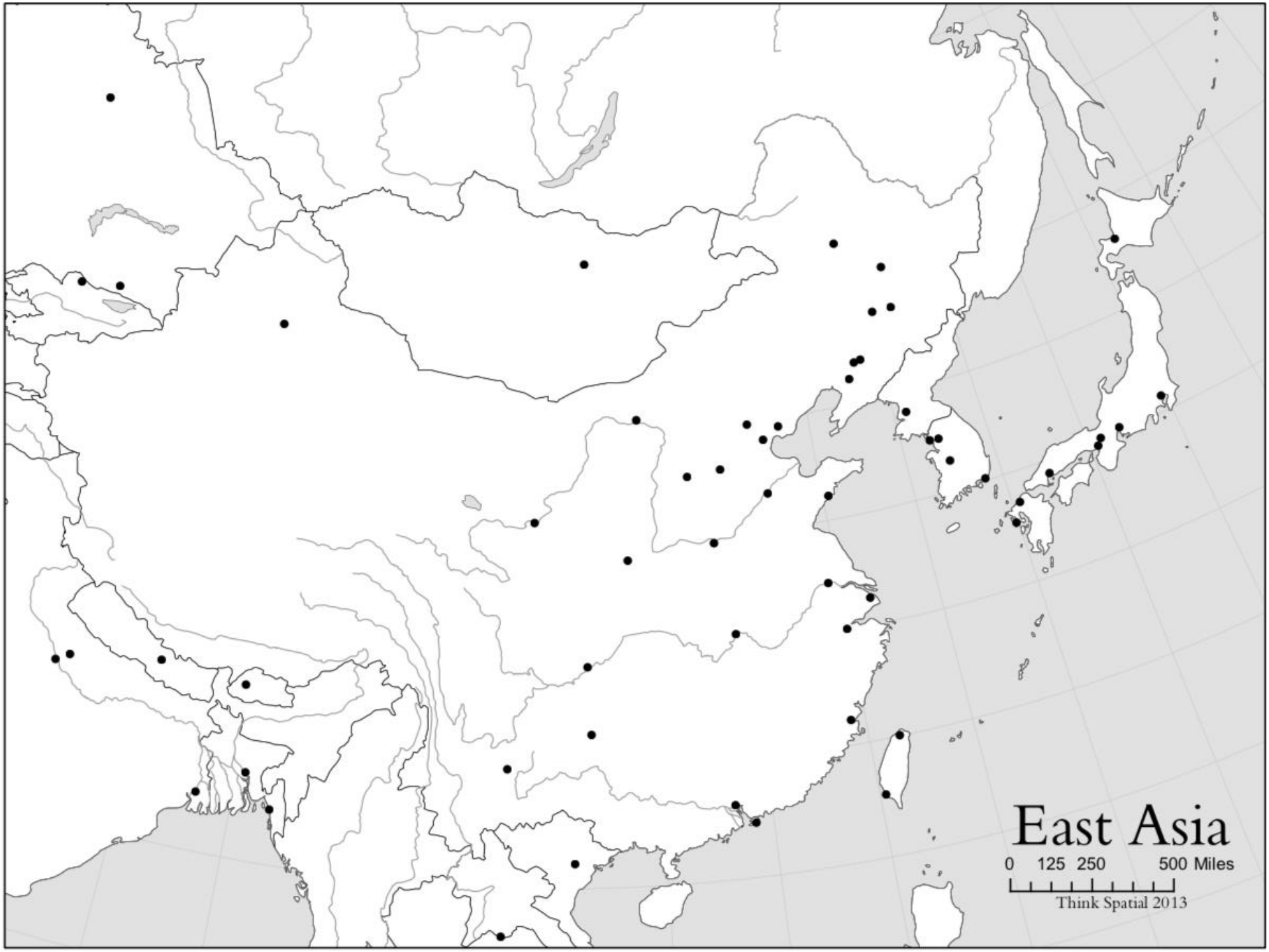
East Asia
0 125 250 500 Miles
Think Spatial 2013

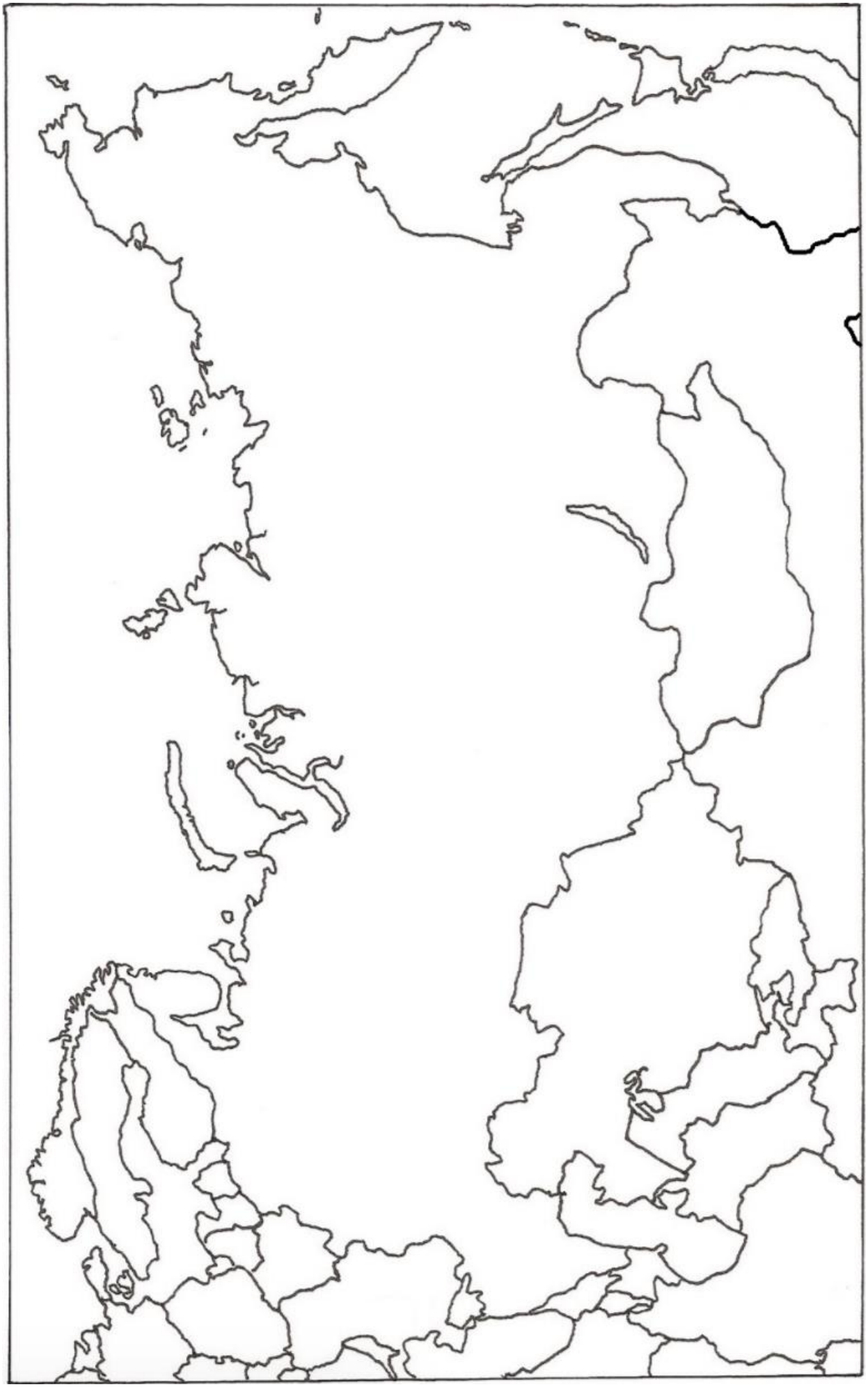

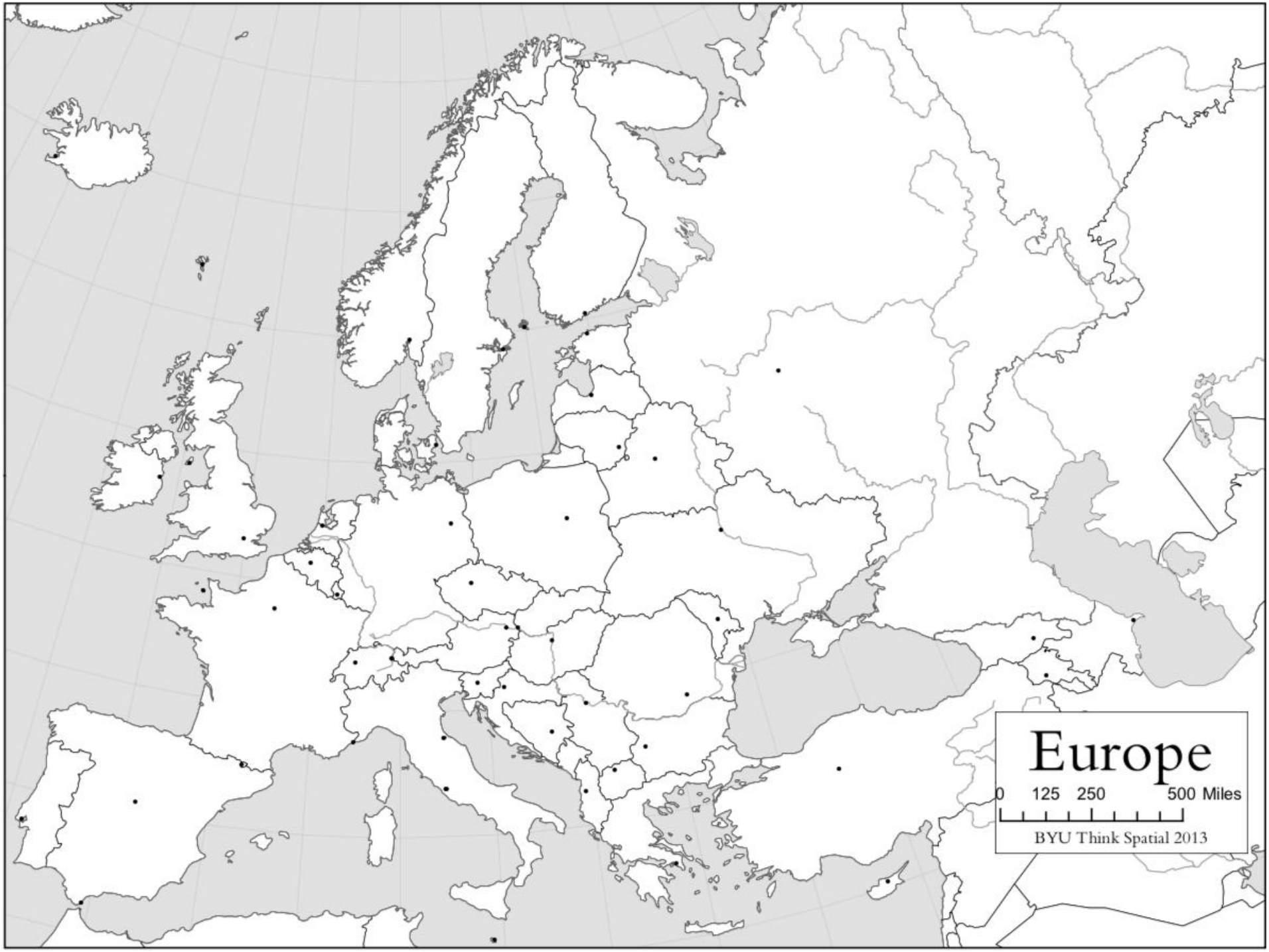
Europe
0 125 250 500 Miles
BYU Think Spatial 2013

Map Labeling Instructions

- All labeling should be straight + horizontal
- Use arrows to show small locations or features – do not cram into a small space
- Color the feature as directed and write the name in black

Map Feature	Symbol and Color
Country	Label
Rivers	Blue line that follow's the river course
Mountain Peaks/Individual Mountains	Brown triangle inside a brown circle
Mountain Ranges	Line of brown triangles
Deserts	Brown circle covering the feature
Plateaus	Red circle covering the feature
Plains	Yellow circle covering the feature
Peninsulas	Green circle covering the feature
Bodies of Water	Outline edges in blue
Any Other Features Not Described Above	Label in black